Name: _____ Date: _____

Math 620 – Practice with Solving for Angle Measures: Homework

Name the relationship: complementary, linear pair, vertical, or adjacent.

1)

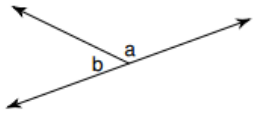

2)

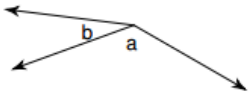

3)

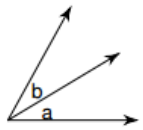

4)

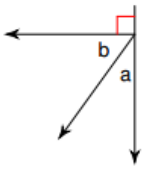

5)

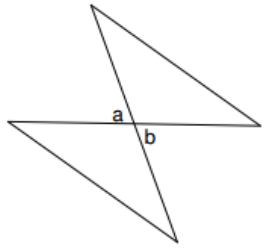

6)

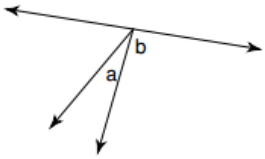

7)

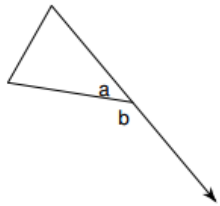

8)

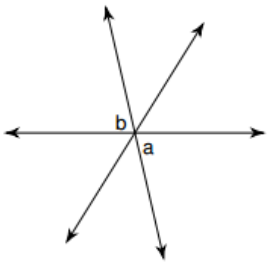

Write and solve an equation to find the missing angle measures. Don't just solve for x! Please find the measures of the angles and write the number of degrees next to each angle!

9.

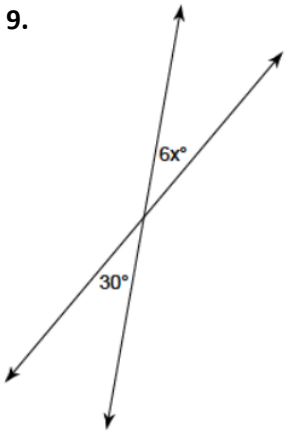

10.

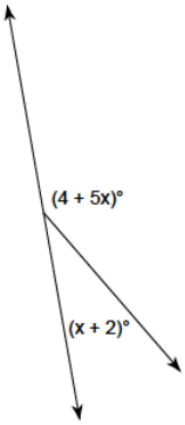

Name: _____ Date: _____

Math 620 – Practice with Solving for Angle Measures: Homework

11.

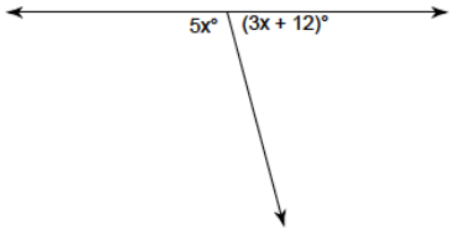

12.

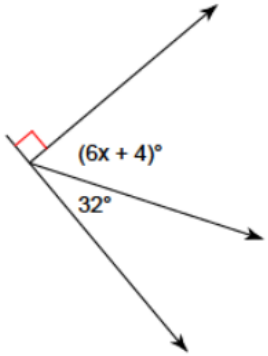

13.

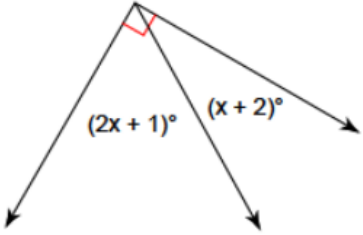

14.

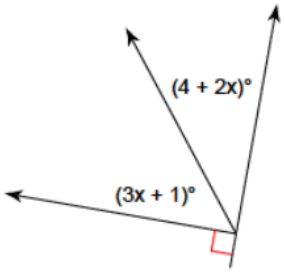